Addition Pairs

Name:	Class:	Date:

Mark	/ 8	%

1) Write the missing numbers [1]

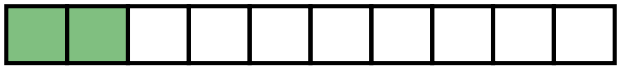

2 and 8 make ☐

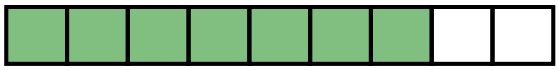

☐ and ☐ make ☐

2)

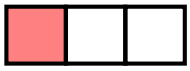

Write an addition sentence to match the strip [1]

☐ + ☐ = ☐

3)

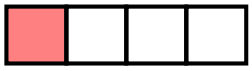

Write an addition sentence to match the strip [1]

☐ + ☐ = ☐

Copyright Mathster.com 2014. Licensed by Your School with permission to redistribute

4)

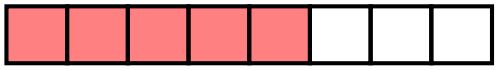

Write an addition sentence to match the strip [1]

____ + ____ = ____

5)

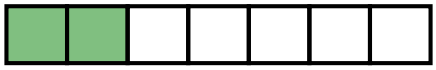

Write an addition sentence to match the strip [1]

____ + ____ = ____

6)

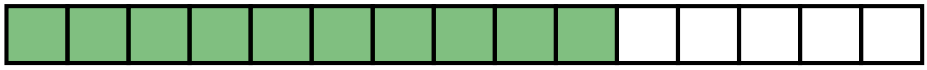

Write an addition sentence to match the strip [1]

____ + ____ = ____

7)

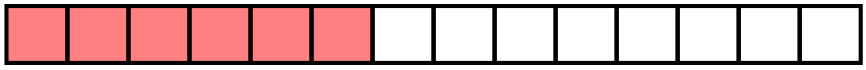

Write an addition sentence to match the strip [1]

____ + ____ = ____

8)

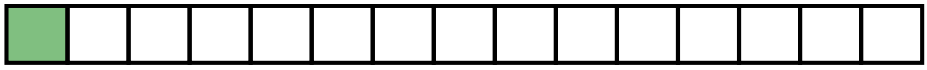

Write an addition sentence to match the strip [1]

____ + ____ = ____

Copyright Mathster.com 2014. Licensed by Your School with permission to redistribute

Solutions for the assessment Addition Pairs

1) 2 and 8 make 10
7 and 2 make 9

2) $1 + 2 = 3$

3) $1 + 3 = 4$

4) $5 + 3 = 8$

5) $2 + 5 = 7$

6) $10 + 5 = 15$

7) $6 + 8 = 14$

8) $1 + 14 = 15$

Copyright Mathster.com 2014. Licensed by Your School with permission to redistribute